Minibeasts Counting

Write in each circle how many minibeasts there are.

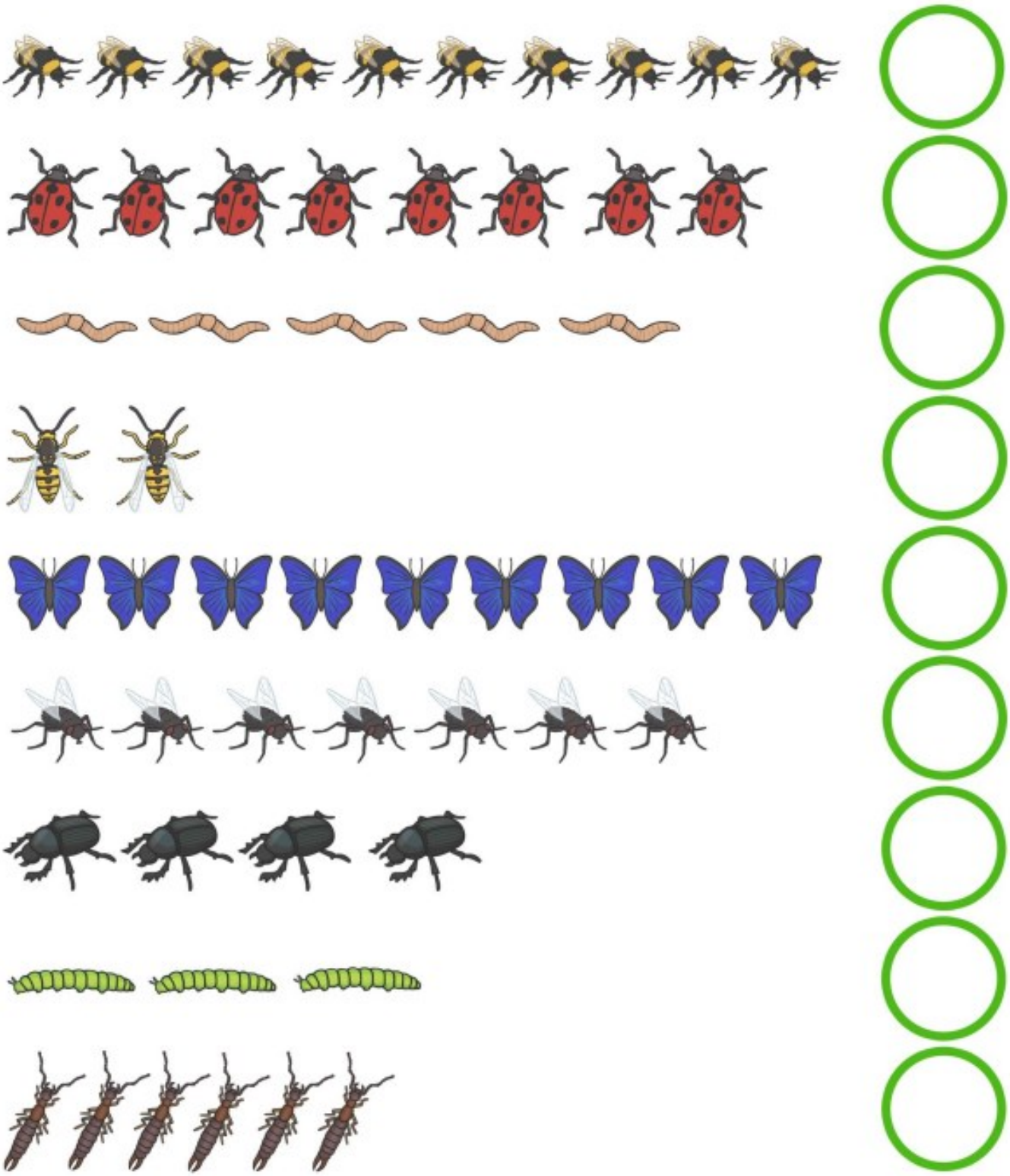

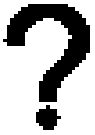

Finish the sentence: In my house there are 2 _____.

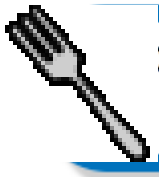

How many forks are there in the cutlery drawer?

_____

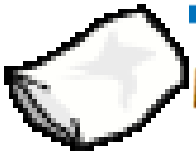

My house has _____ pillows altogether.

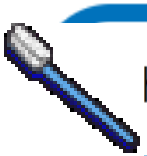

There are _____ toothbrushes in the bathroom.

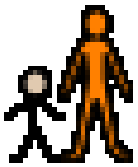

_____ adults live in my house.

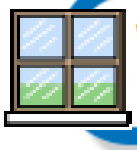

We have _____ windows.

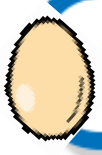

There are _____ eggs in the kitchen.

On the Farm

I Spy and Count

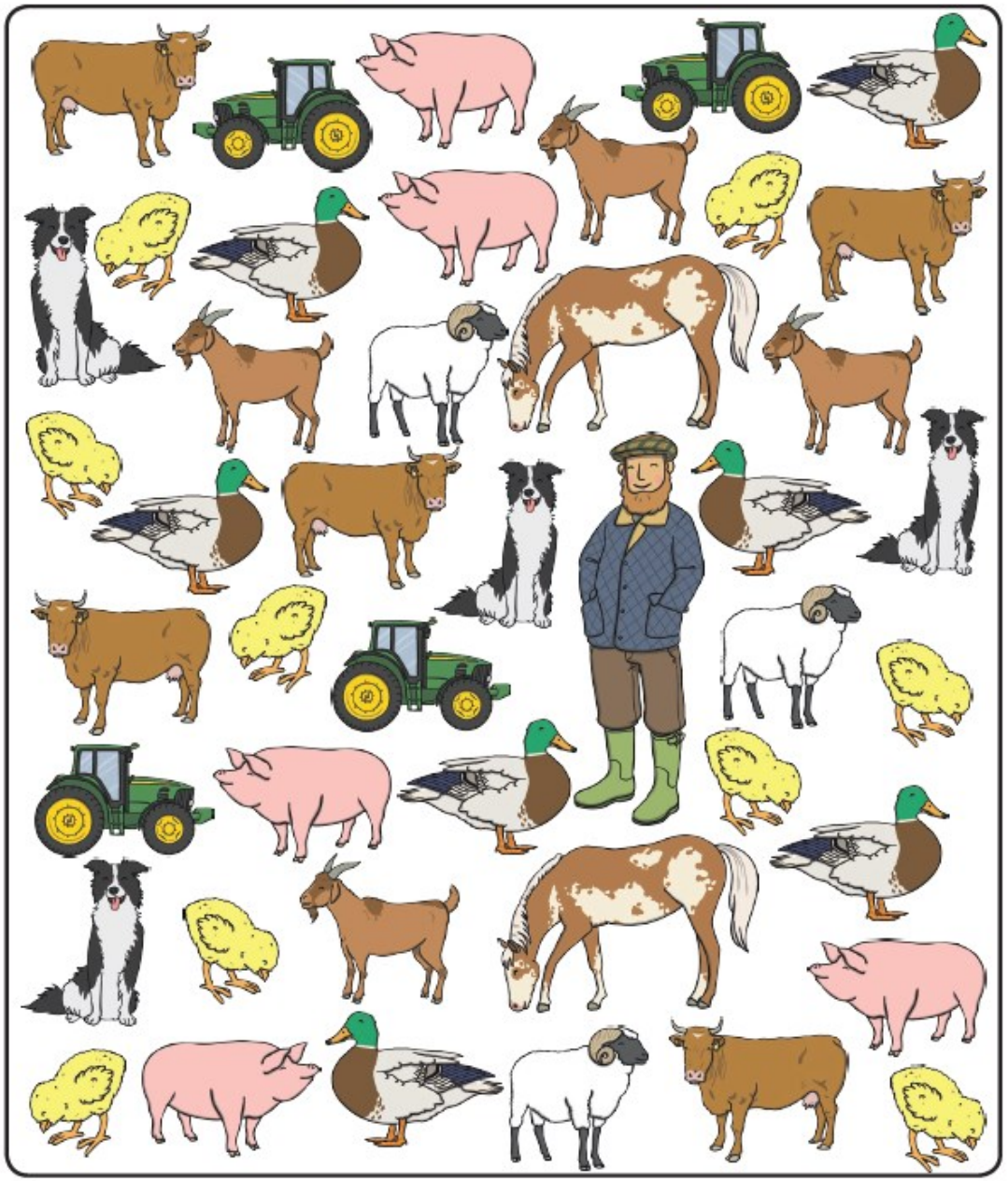

On the Farm Checklist

Count the number of each farm item and write the numeral in the box.

- [ ] cows 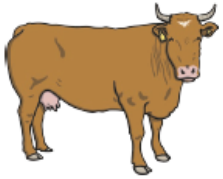
- [ ] ducks 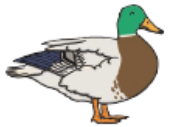
- [ ] chicks 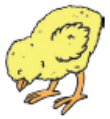
- [ ] sheep 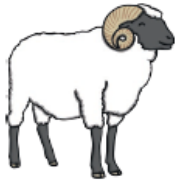
- [ ] horses 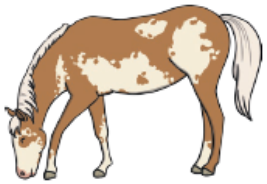
- [ ] pigs 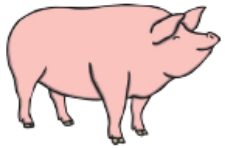
- [ ] farmer 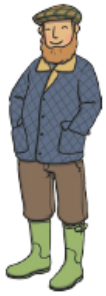
- [ ] dogs 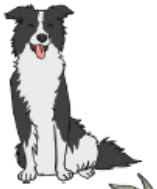
- [ ] goats 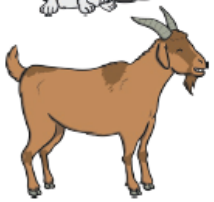
- [ ] tractors 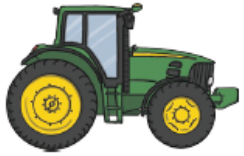

Minibeast Addition

Write the answers in the circles. Then write the number sentence on the line below.

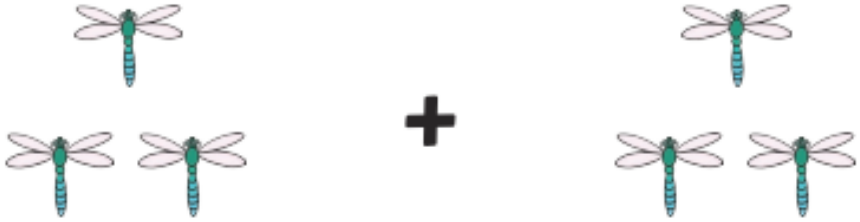

+ = ◯

_____

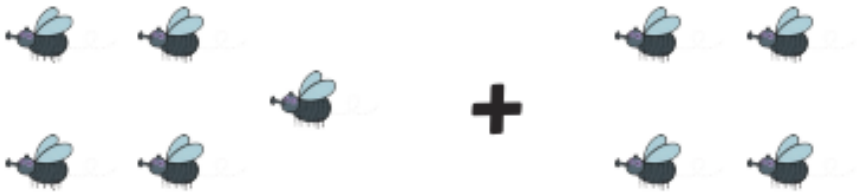

+ = ◯

_____

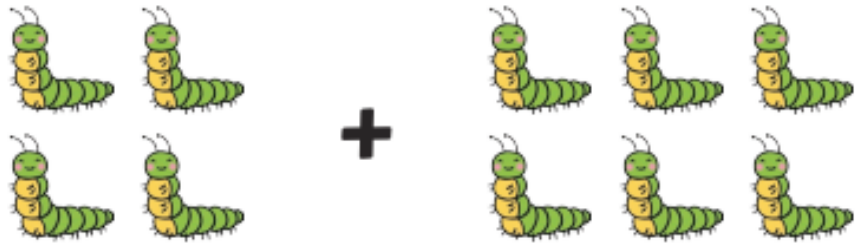

+ = ◯

_____

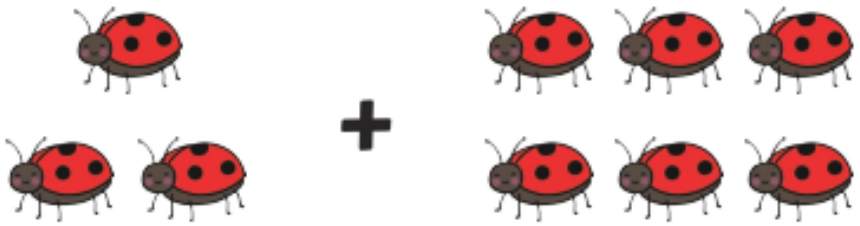

+ = ◯

_____

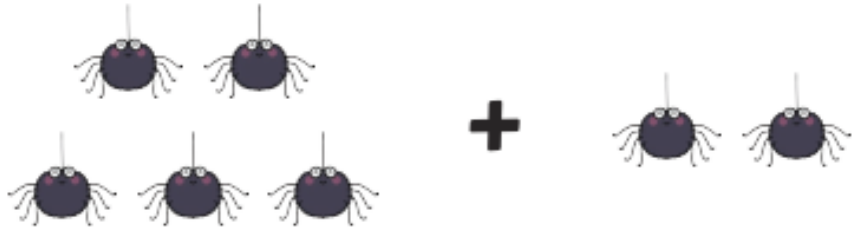

+ = ◯

Greedy Monster Taking Away Activity Sheet

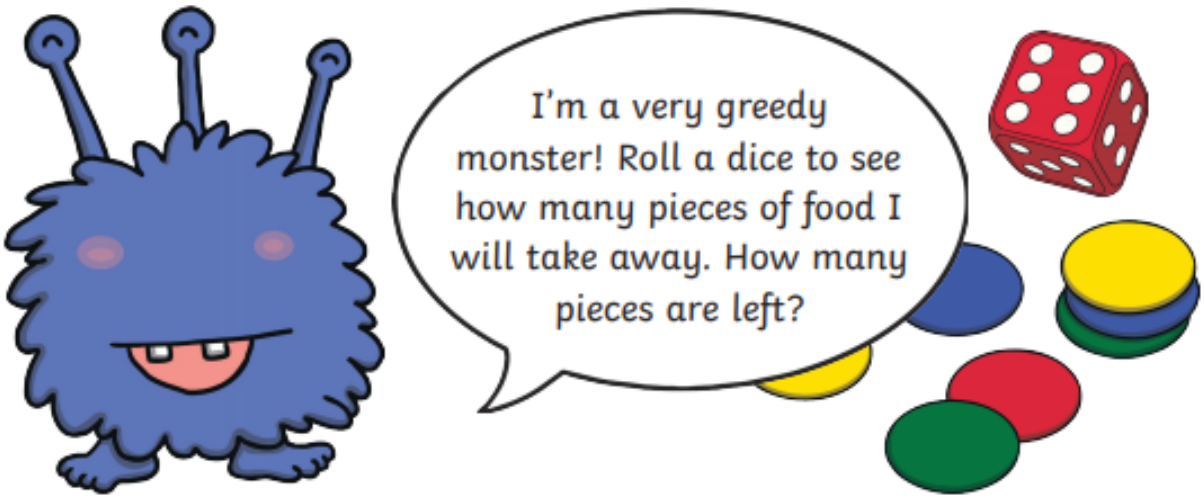

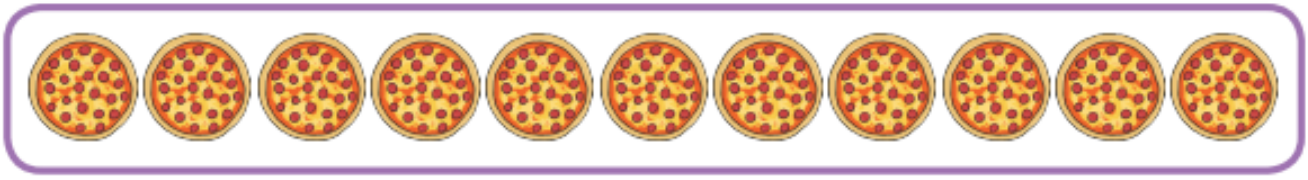

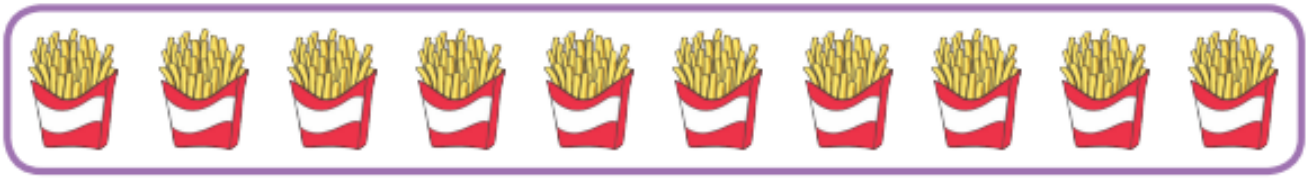

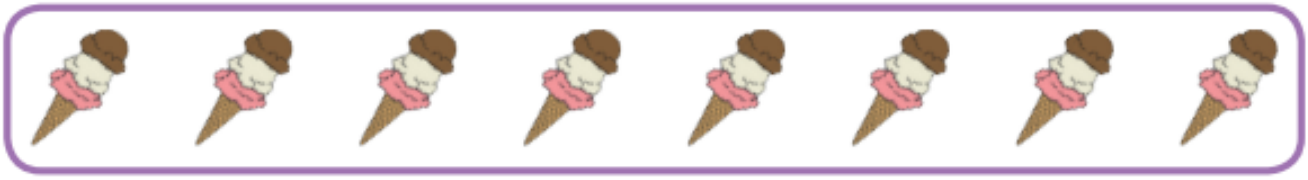

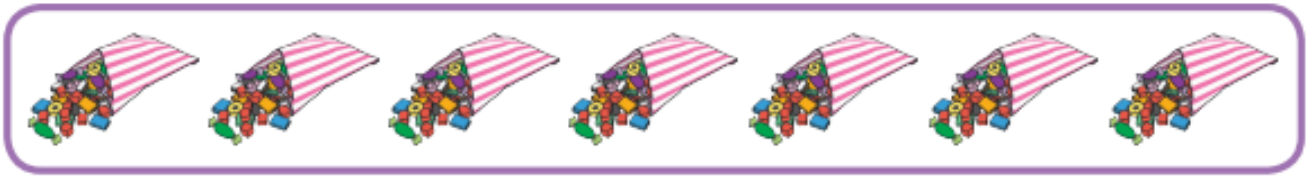

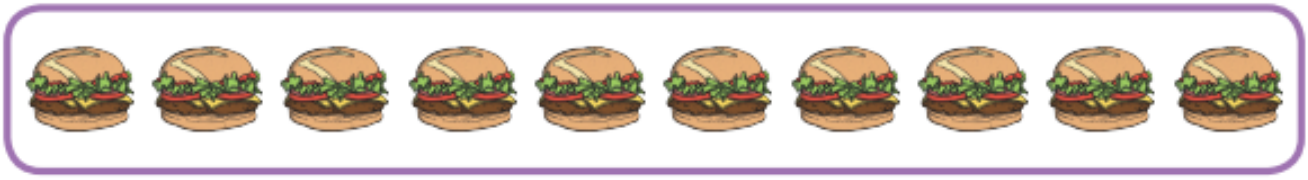

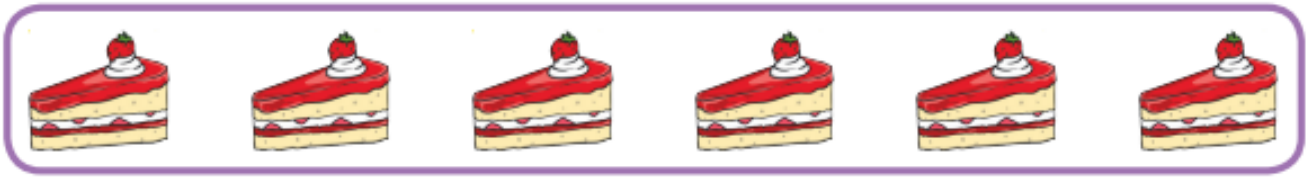